AL KHOZAMA INTERNATIONAL SCHOOL, DAMMAM

Affiliated to CBSE – New Delhi, No: 5730019

EVALUATION – 1 (2017 – 2018)

Subject: SCIENCE

Invigilator's Signature

Date: 11.06.2017 **Set: A** **Time: 2 Hours**

Class: 3 Sec: ____ **Max Marks: 50**

Name: _____ **Roll No. : _____**

SECTION	A	B	C	D	TOTAL MARKS
MAX.MARKS	20	30			50
MARKS OBTAINED					
MARKS AFTER SCRUTINY					

Scrutinizer's Signature

Examiner's Signature

Instructions to the Candidates:

1. Please check that this question paper contains all the printed pages.
2. All answers must be written in the space provided.
3. Do not write anything in the margin.
4. Do not leave the examination hall without handing over the answer paper to the invigilator.

SECTION - A

I) Choose the correct answer. **(1x 5 =5)**

1. The flat surface of the leaf is called the _____.
   a. vein b. margin c. leaf blade
2. An insect's _____ is also called as feelers.
   a. wings b. antennae c. abdomen
3. _____ can replace their lost body parts.
   a. Earthworms b. cockroach c. butterflies
4. Cooking food directly with the heat from coal is called as _____.
   a. baking b. grilling c. frying
5. _____ are the kitchen of the plants.
   a. Roots b. Stem c. Leaves

II) Write the scientific terms. **(1x 5 =5)**

1. Line like structures that run across the leaf blade are called as _____.
2. Middle part of an insect's body is called as _____.
3. A list of animals that a show who eats whom is a _____.
4. Animals that eat both plants and animals are called as _____.
5. The process by which food is cooked using steam from water is called as _____.

III) Write true or false .If false, Rewrite the correct statement. If true justify.

(1x 5 =5)

a) Cooking does not make the food tasty. _____

_____

_____

b) Leaf margin connects the leaf to the branch or stem. _____

_____

_____

c) Frying is the healthiest way of cooking. _____

_____

_____

d) Lion is an example of herbivores animal. _____

_____

_____

e) Plants cannot live without leaves. _____

_____

_____

IV) Write in a sentence **(1x 5 =5)**

A. Circle the odd one out and give reason:

a. Bear , Tiger, Cheetah , Lion

_____

_____

b. Apple , carrot, potato, orange

_____

_____

B. Name me and mention my food habits :

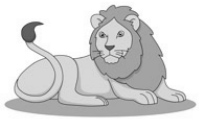	
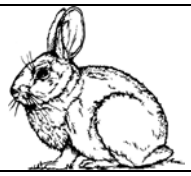	
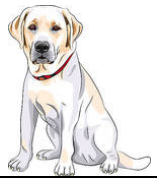	

SECTION - B

V)

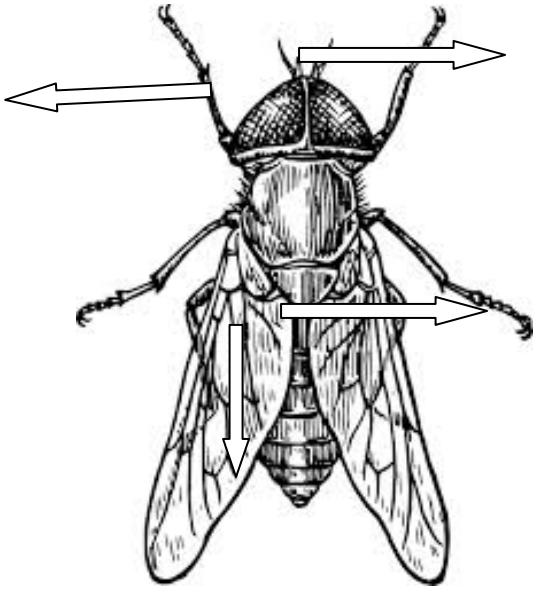

Identify and label the parts of an insect. **5 M**

VI) Answer the following **16 M**

1.

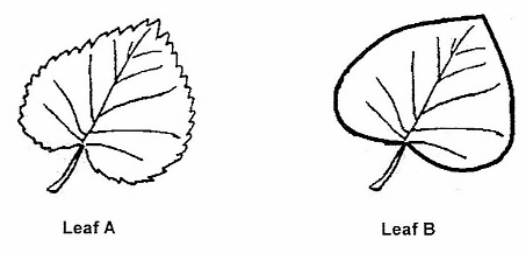

Look at the pictures and write one similarity and one difference between the two. **2 M**

_____

_____

_____

2. What kind of food these animals eat? Give reason for your answers : **4 M**

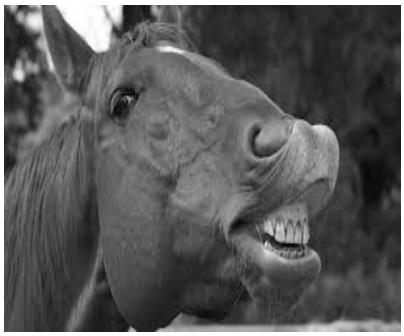

a)

_____

_____

_____

_____

b)

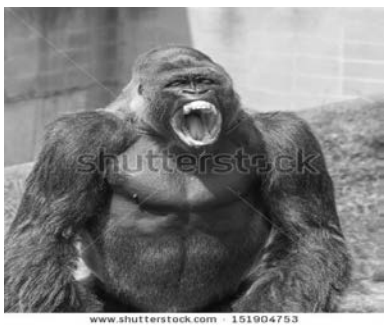

_____

_____

_____

_____

_____

3. Identify and name the cooking method shown in the picture **2 M**

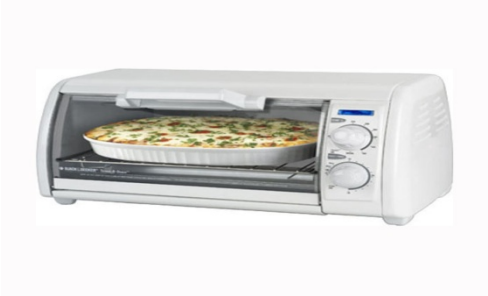	
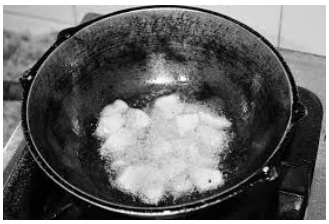	

4. Arrange the following to create a food chain **2 M**

   a. Worms, cranes, plants, fish

   _____

   b. Ladybird, plants, snake, mouse, vulture

   _____

5. Name the animal and write the ways in which they get and eat their food. **4 M**

   a. 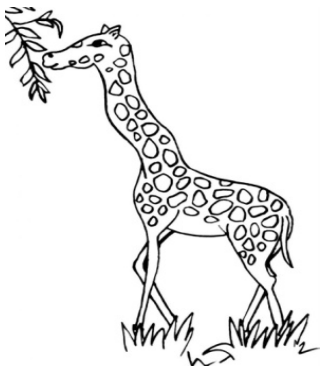

   _____

   _____

   _____

   _____

   _____

   _____

b.

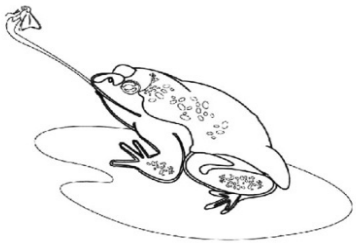

6. Why do earthworms come out of the soil during rainy season? **2 M**

VII) Answer the following **(3x 3 =9)**

1. Differentiate between the two and give one example for each

Simple leaf	Compound leaf

2. You invited an ant, mosquito and a butterfly at home. Write the food you would give them to eat on the plate below

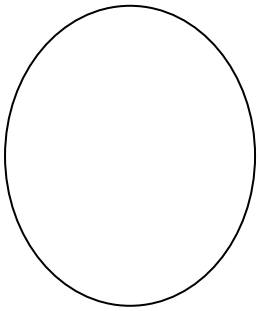

Ant's Food

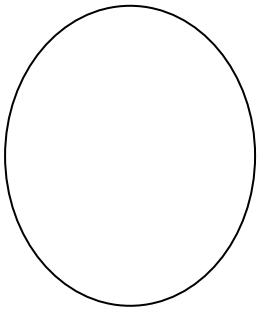

Mosquito's Food

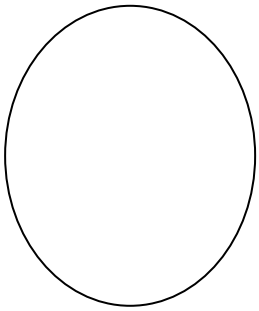

Butterfly's Food

3. Complete the table

Name of the Insect	Which body part does this insect use to move	What is the movement of this insect called ?
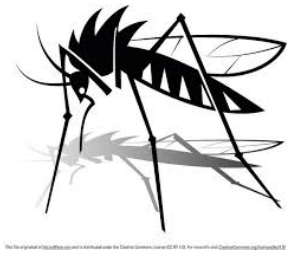		
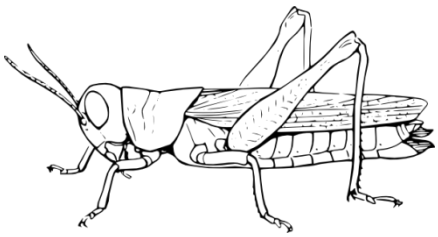		
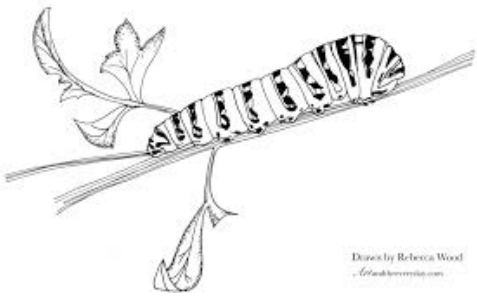		