NEW AL WUROOD INTERNATIONAL SCHOOL, JEDDAH, K.S.A

Affiliated to CBSE – New Delhi

WORK SHEET –1
GRADE: VI
FIRST TERM EXAM, 2019-20
SUBJECT: SCIENCE
BLOCK NO:1,2,5,6,7.

SECTION-A

I) Answer in a word:

1. What is the name of the solid obtained after filtration or evaporation?
2. Name the process in which solid changes directly into a gas skipping the liquid state.

II) Answer in a sentence:

3. How does the density of an object related to the property of 'sink and float'?
4 What is the importance of grouping objects?
5. Why does the government help farmers produce food?
6. Identify the given separating mixture processes

a. 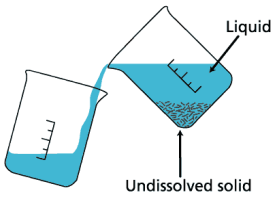

b. 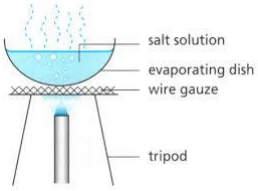

c. 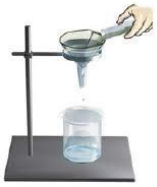

7. Find out the odd one from the given below items
   a) Sugarcane, potato, cumin, ginger
   b) Cheese, curd, paneer, butter, honey
8. What is the importance of a balanced diet? Explain with examples

III) Answer the following

9. Threshing is followed by winnowing to separate husks from grains. How are the two methods different?
10. Black pulses and small black stones have been mixed together by a student in science class. Will handpicking be an effective method of removing the stones from the pulses?
11.. Make a classification chart of animals based up on their food habit.

12. The handles of the tool like screwdrivers and pliers used by electricians or repair work usually has plastic or rubber covers on them. Can you explain why?

13. Identify the given deficiency diseases and write its symptoms

a) 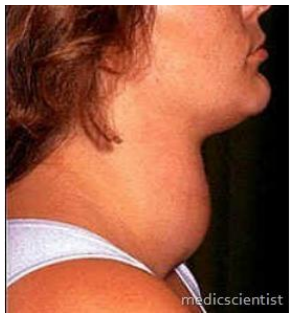

b) 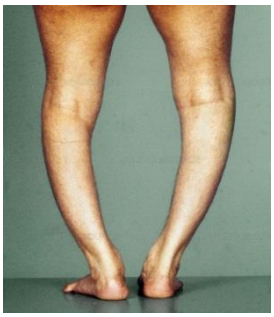

14. Which types of separations are given below? What is the common name for this Separation? Write one example for each.

(a) 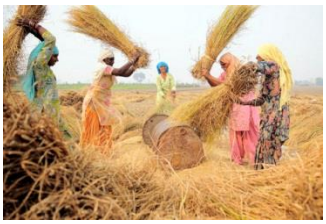

(b) 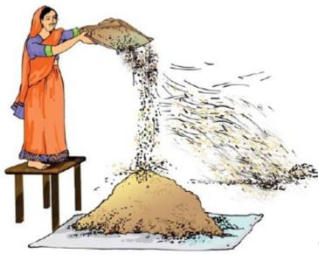

(c) 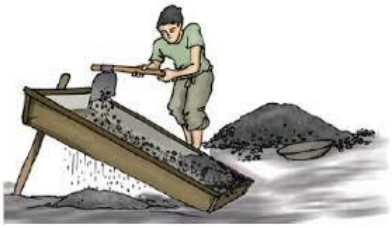

VI) Answer in briefly

15.

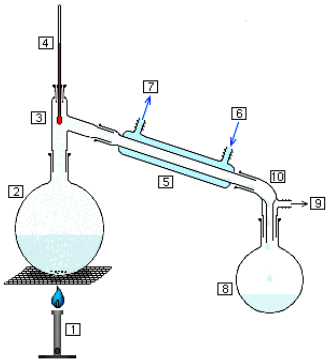

Write any three application of centrifugation method. And label the parts of the given distillation process.

16. Write your any four favorite dishes name and complete the given chart below

Dish	Ingredients	From plant	From animal	Which animal/which plant part

17. Use the following list of objects to answer the question.

Umbrella, sugar, spectacles, jackets, bucket, plastic jar, chalk, wooden frame, honey, aluminum foil, silver spoon, shampoo, milk, notebook.

(i) Sort the objects in to five different groups based on their property.

SECTION-B

18. Which of the following will sink in water?
a) Cooking oil b) boat
c) Plastic bottle d) salt

19. _____ is an example for magnetic substance.
a) Sand b) salt
c) Husk d) nail

20. The texture describes the _____ of an object.
a) Color b) Feel
c) Smell d) Hardness

21. Which one is not related to filtration?
a) Residue b) filtrate
c) Funnel d) sedimentation

22. Pulses are rich source of
a) Fibre b) Minerals
c) Roughages d) Proteins

23. Solution required for starch test is _____
a) Copper sulphate b) caustic soda
c) Iodine d) calcium carbonate

24. Deficiency of vitamin C is_____
a) Anemia b) beriberi
c) Night blindness d) scurvy

25. Which substance provides energy to the body when consumed?

a) Minerals b) Carbohydrates
c)Vitamins d)Water