NEW AL WUROOD INTERNATIONAL SCHOOL, JEDDAH, K.S.A

Affiliated to CBSE – New Delhi, Affiliation No. 5730008

WORKSHEET

GRADE: III

ANNUAL EXAMINATION

SUBJECT: MATHEMATICS

---

1) Fill in the blanks:

a) There are _____ weeks in a year

b) There are _____ months with 31 days

c) There are _____ days in a leap year

2) Name the months that have 30 days?

3) Make a calendar for February 2019 if January 2019 ends with Thursday?

February 2019

S	M	T	W	T	F	S

4) Make a timeline to show the different festivals for the year 2019?
Holi- March, Pongal – January , Diwali – October, Id – e-Milad - June, Christmas – December, Gandhi Jayanthi – October.

5)

2019 JANUARY						
SUN	MON	TUE	WED	THU	FRI	SAT
		1	2	3	4	5
6	7	8	9	10	11	12
13	14	15	16	17	18	19
20	21	22	23	24	25	26
27	28	29	30	31		

A) Republic day was on January 26th, 2019, what day was it? _____

B) How many Thursdays does January 2019 have? _____

C) What day of the week is January 19th, 2019? _____

6) Draw the hour hand to show the given time?

A) 3:00

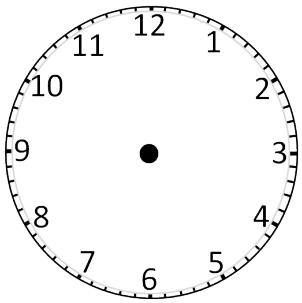

B) 12’0 clock

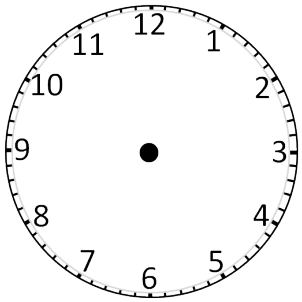

7) Write the given time in two different ways?
   A) Eleven forty-five

   B) Eight fifteen

8) List three things that you can do in about an hour?

9) Give one activity that you can do at the given time?

   A) 10:00 PM

B) 7:00 AM

C) 6:30 PM

10) What time will it be 3 hours after 2:15?

11) Draw the minutes and hour hand for the given time?

A) 6:30

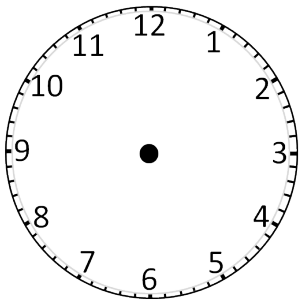

B) 2:15

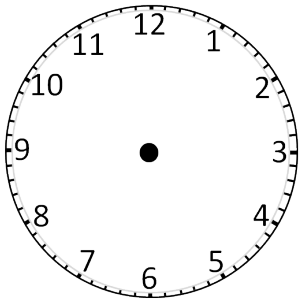

12) Where would the minutes and hour hand be for the given time?

A) 6:30

B) 7:45

13)

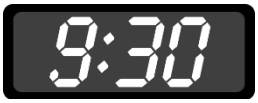

Draw analogue clock to show the time