NEW AL WUROOD INTERNATIONAL SCHOOL, JEDDAH,K.S.A

Affiliated to CBSE – New Delhi

EVALUATION – 3, (2018 – 2019)

Subject: Mathematics

OVERALL REVISION WORKSHEET

Name:_____ Class: II Sec:_____ Date: _____

1. Write the number you see and then draw the number you need:

A.	Make 400	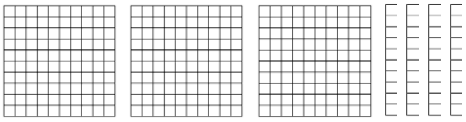 _____
B.	Make 500	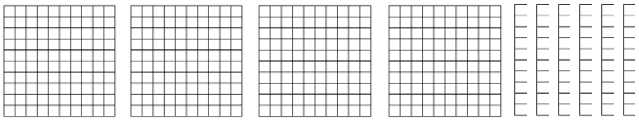 _____

2. Fill in the missing numbers

A.	303	306	309			
B.	805	810			825	

3. Expand the following:

a) 701=

b) 453=

4. **Draw the place value Blocks to show 315.**

5. **Write the sum as a 3-digit number.**

   a. **600 + 40 + 4 =**

   b. **400 + 60 =**

6. **Write the number names.**

   a. **524 =**

   b. **808 =**

7. **Expand the numbers and add.**

a. 41 + 29 = _____	**b. 13 + 58 = _____**

8. Solve by column method.

a. 38 + 40 = _____	**b. 25 + 19 = _____**

9. Write and solve a story problem for 12 + 10? (any method)

_____

_____

_____

10. Solve the given story problem.

a. Rayan has 41 sums for homework. He completes 25 of them.

How many more sums does Rayan have to do?

11. Use place value blocks to subtract 61 – 7 =

12. Solve 54 – 21 using the column method.

13. Solve the following:

Question	Place Value Blocks	Column Method
33 - 2 = _____		

14. Identify whether to add or subtract and solve the problem.

Story Problem	Bar Model	Solve	Answer
Gita has 15 chocolates. She gave 8 chocolates to her sister. How many chocolates are left with her?	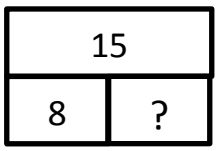 I need to _____		

15. How much change will you get back if you have only 10 Rupees with you to buy any of the given items.

PEN	Pencil	Eraser	Sharpener
₹8	₹5	₹3	₹4

	Items	Amount	Change amount
A.	Pen		
B.	Pencil		
C.	Eraser		
D.	Sharpener		

16. Write the total value.

a. ₹10 + ₹5 + ₹5 = _____

b. ₹10 + ₹20 + ₹5 = _____

17. How will you pay for these items?

a. Tiffin box = ₹25

_____

b. Water Bottle = ₹30

_____

18. Identify the notes and coins:

a) 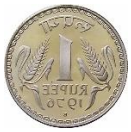

_____

b) 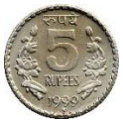

_____

c) 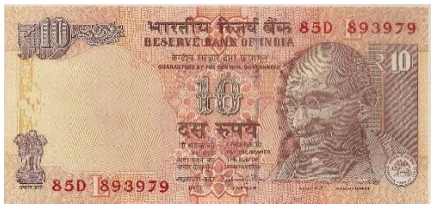

_____

d) 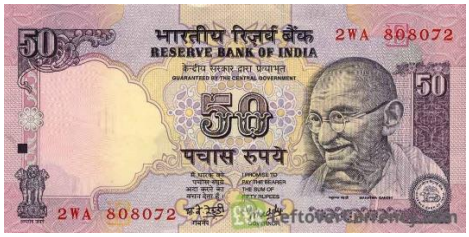

_____

19. Make a table using the tally marks and answer the questions:

a. **Tomato = 5**
b. **Carrot = 4**
c. **Onion = 6**
d. **Brinjal = 3**

Vegetables	Tally Marks
Tomato	
Carrot	
Onion	
Brinjal	

A. How many onions are there? _____

B. How many brinjals are there? _____

20.

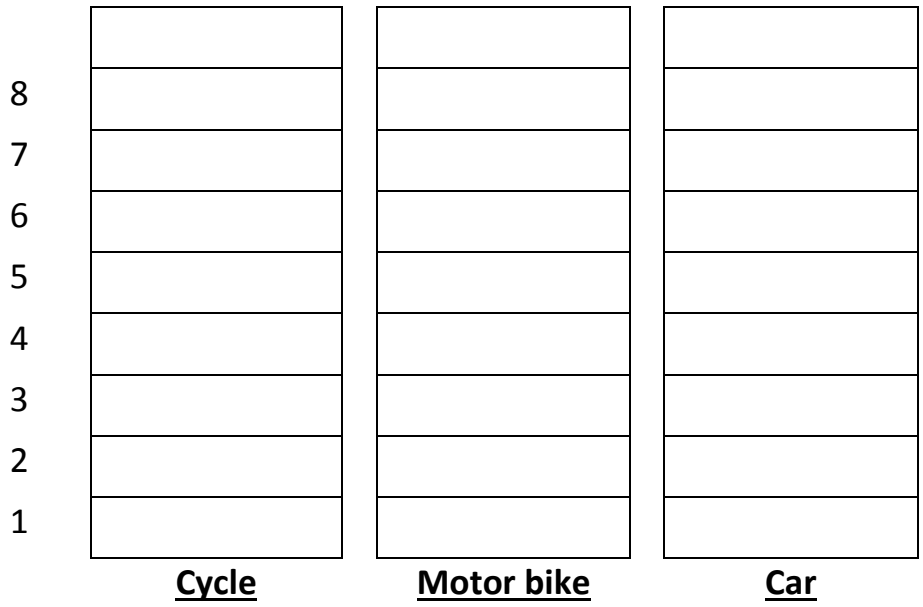

Make a pictograph by using the given information.

<u>Favourite Vehicles</u>

Vehicles	Number of students
Cycle	卌
Motor Bike	III
Car	卌 I

Favourite Vehicle

a. Write the name of the vehicle which is liked the most?

_____

b. Number of children who like Cycle = _____

21. Make a block graph by using the given information.

Favourite Sports

Sports	Number of students
Ludo	卌
Carrom board	III
Chess	II

Favourite Sports

8			
7			
6			
5			
4			
3			
2			
1			
	Ludo	**Carrom Board**	**Chess**